Star Batch

Grand Test – 1

SOCIAL STUDIES – 10th Class

Topic: Mapping Skills (Paper 1)

Star Batch

Paper 1 – Map Pointing

1. The south most point of India main land
2. The south most latitude in degrees
3. The West most point of India
4. The west most longitude in degrees
5. Indian Standard Meridian
6. The city which is passes Indian standard meridian
7. The State where sunrise first
8. The highest peak in India
9. The prime latitude which is passes through India
10. The second longest peninsular river
11. Rajasthan
12. Hiware Bazar
13. Chhattisgarh
14. Rampur
15. West Bengal
16. Tripura
17. Kerala
18. Uttarapradesh
19. Madhya Pradesh
20. Chhattisgarh
21. Berhampur
22.

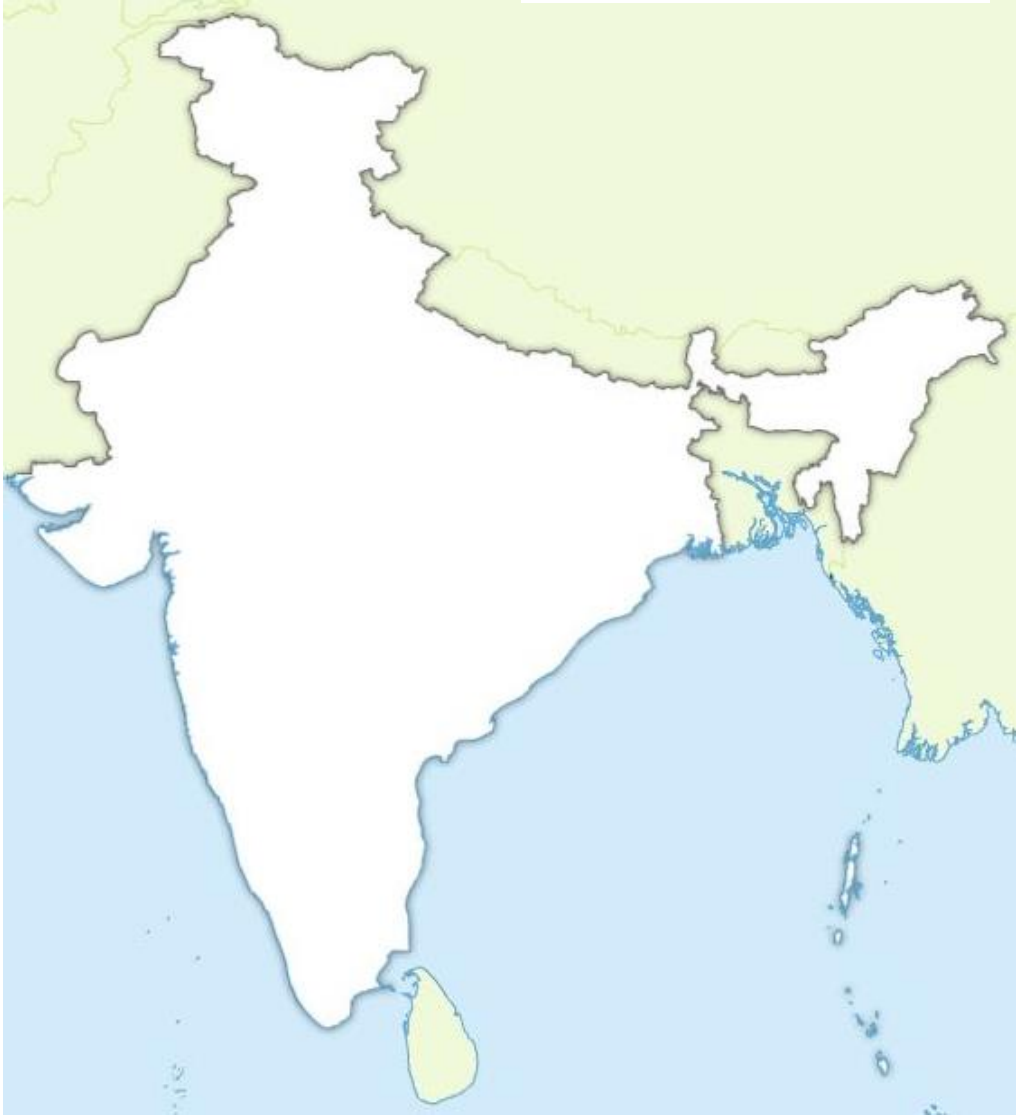

Amaravathi

23. Jammu & Kashmir
24. Ladak
25. National Capital Territorial
26. Chandigarh
27. Pondicherry
28. Daiu Daman
29. Dadranagar Haweli
30. The Islands formed due to volcanic eruption
31. Coral Islands
32. Pakistan
33. Afghanistan
34. China
35. Nepal
36. Bhutan
37. Myanmar
38. Bangladesh
39. The nearest country of India in water
40. The nearest country to Lakshadweep
41. The strait separating Srilanka from India
42. The gulf between Srilanka and India
43. The Highest peak in Nilagiri Hills
44. The Highest peak in Western Ghats
45. The highest peak in Eastern Ghats
46. The highest peak in South India
47. Ooty
48. Kodaikenal
49. Nonadanga
50.

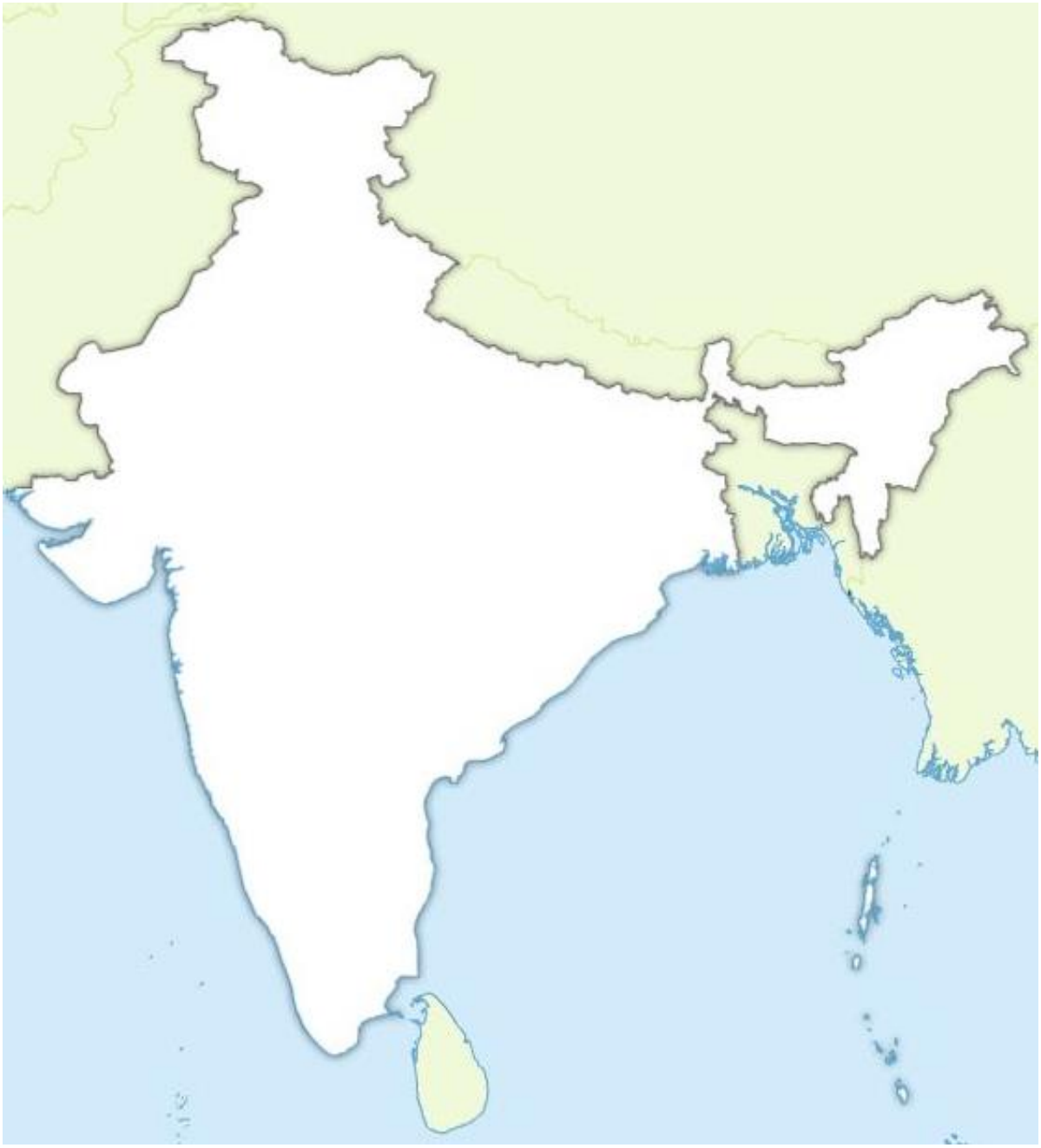

Nallamallas

Paper 1 - Map Reading

1.

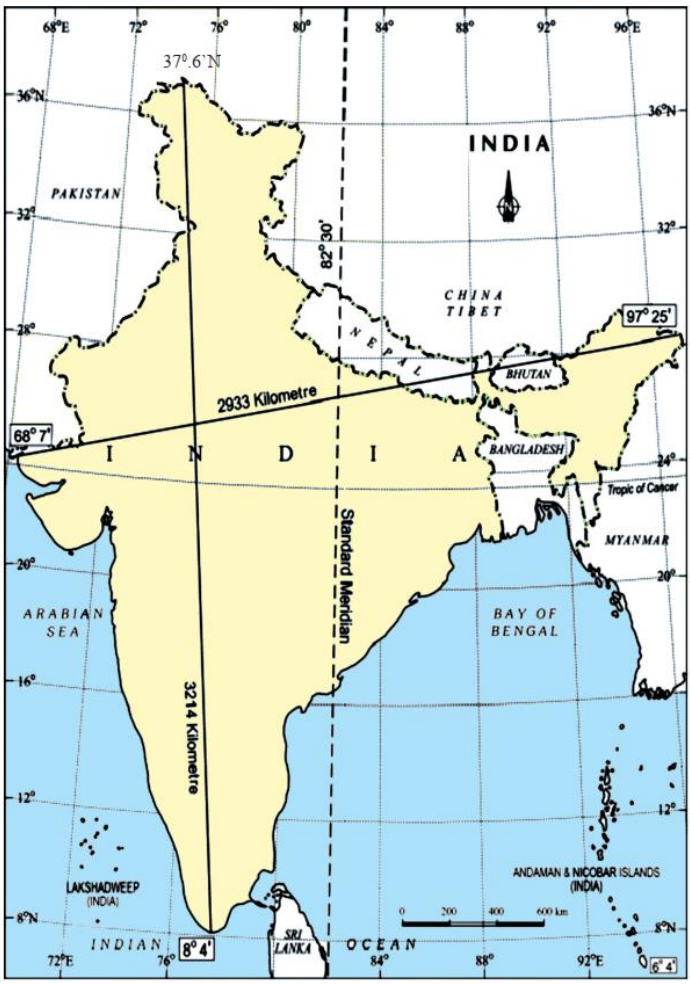

Read the following map and answer the below questions.

i. Write any two boundary countries of India?

ii. The South most latitude of India?

iii. The East most longitude of India?

iv. The West most longitude of India?

v. Which is Indian Standard Meridian?

vi. The length between east most point to west most point?

2.

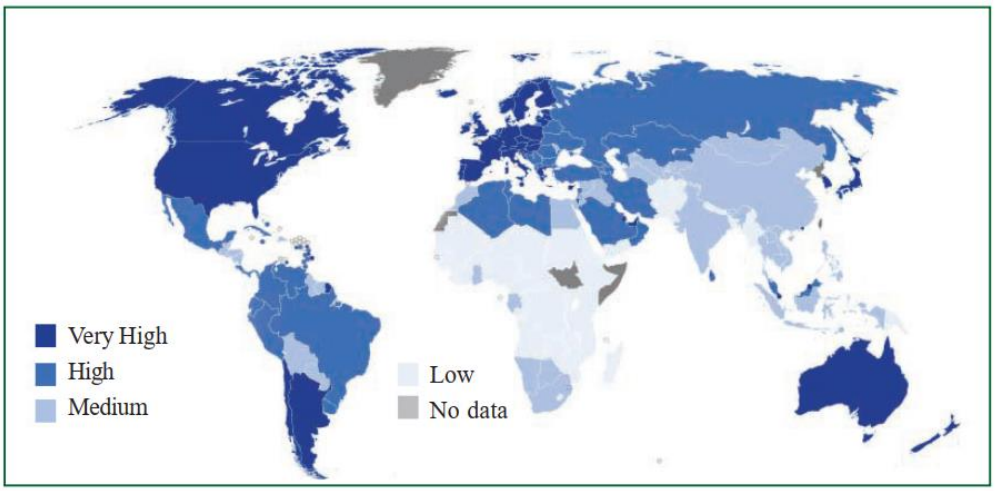

Read the following map and answer the below questions.

Map 1 : World map showing HD Index. Identify various patterns in different continents.

i. Name any two countries with very high HDI?

ii. Name any two countries with medium HDI?

iii. India is in which group of HDI?

3.

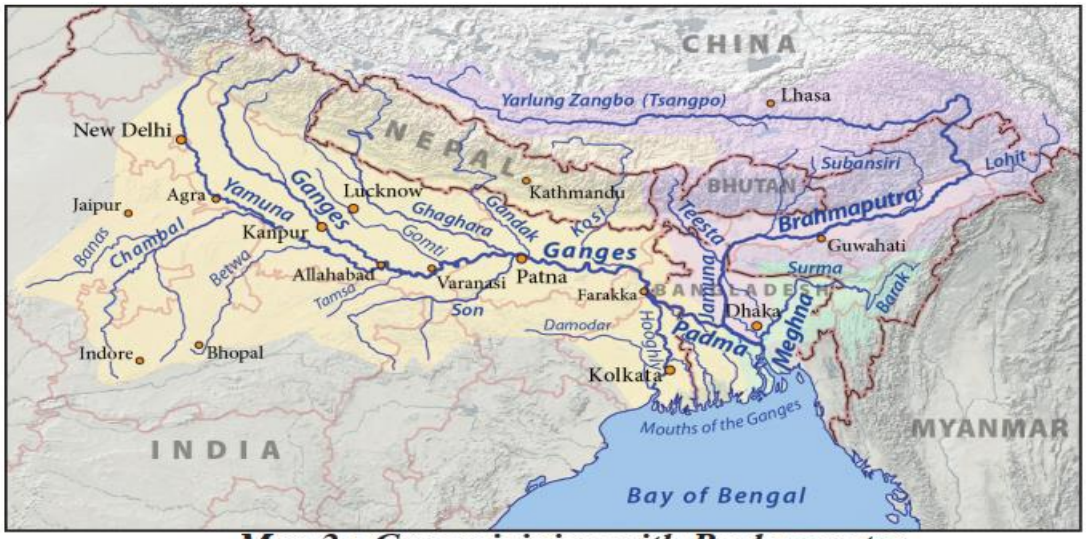

Read the following map and answer the below questions.

Map 2 : Ganga joining with Brahmaputra

i. Which are the North tributiries of Ganges?

ii. Which are the South tributiries of Ganges?

iii. Which city situated on the bank of Yamuna?

iv. Lucknow is situated on the banka of which river?

4.

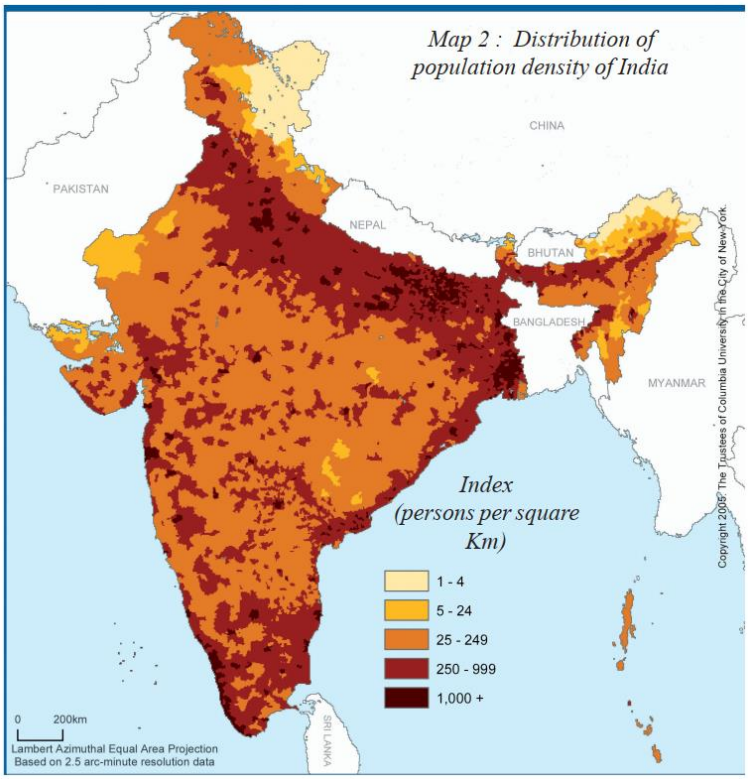

Read the following map and answer the below questions.

i. Find out if there is any relationship between relief features of India and population density.

ii. Identify major urban centers across the country. How do you explain the high population density in the cities?